Name:_____

Correctly complete the following table concerning ABO and blood groups:

Blood Type	Surface antigens on RBC	Antibodies found in plasma
Type A	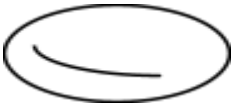	
Type B	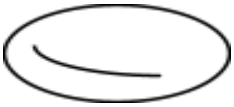	
Type AB	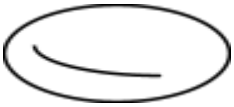	
Type O	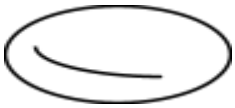	

What is the difference between Rh+ and Rh-?

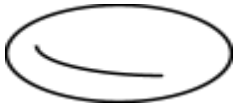

Rh+

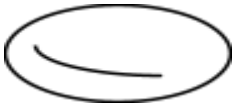

Rh-

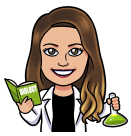

What is your blood type?

©LearningBiologywithDrVanessa